Mit hæfte om plus

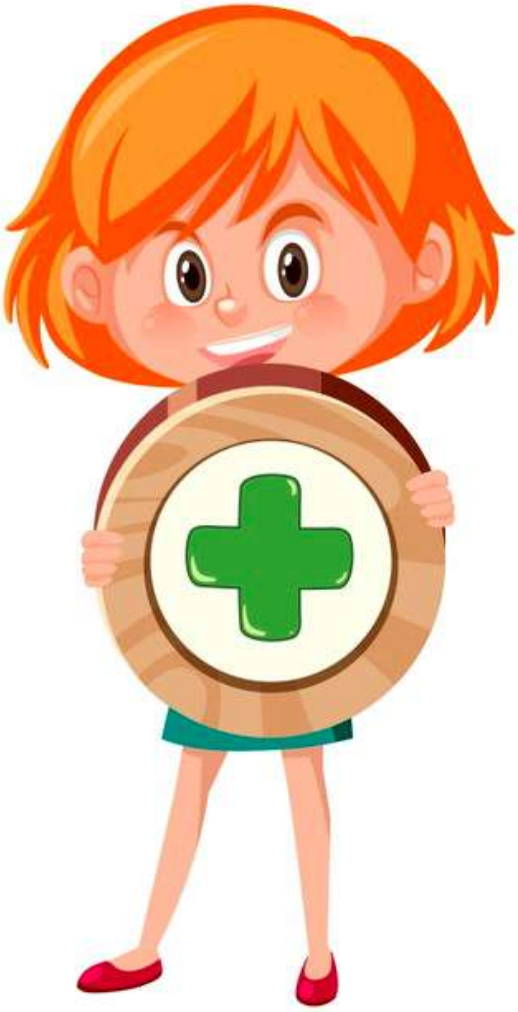

Mit navn:

© legoglektie.dk

Plus

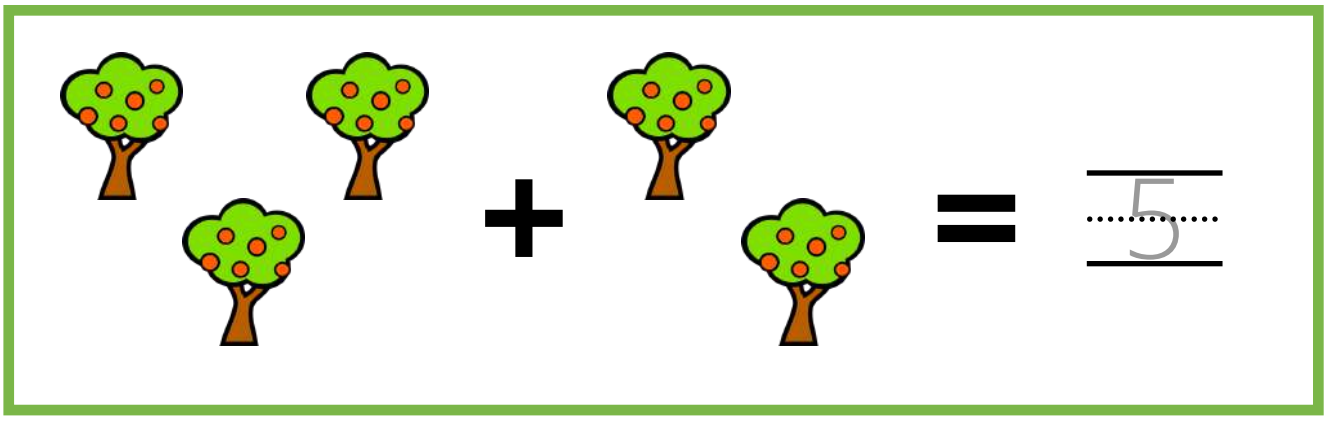

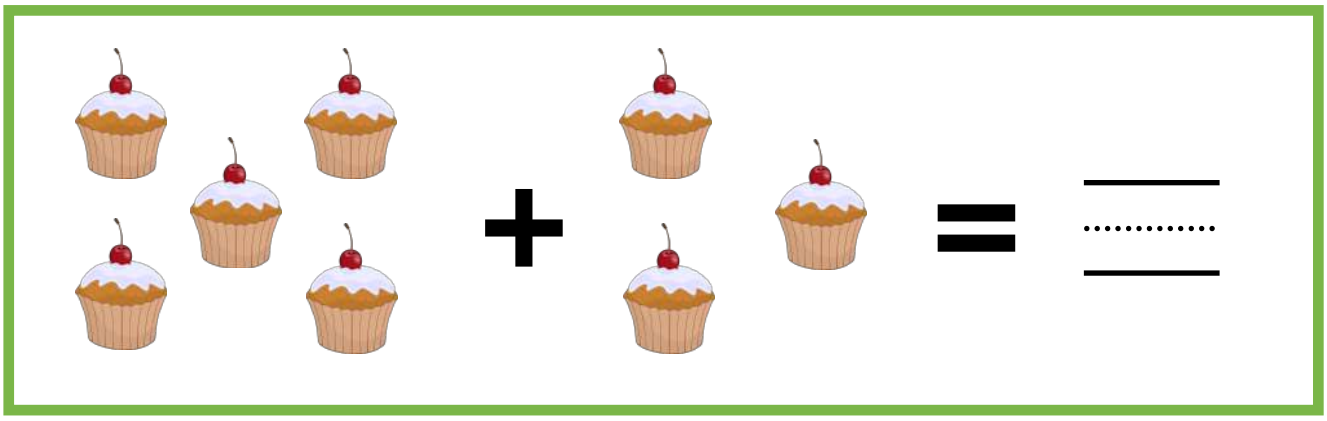

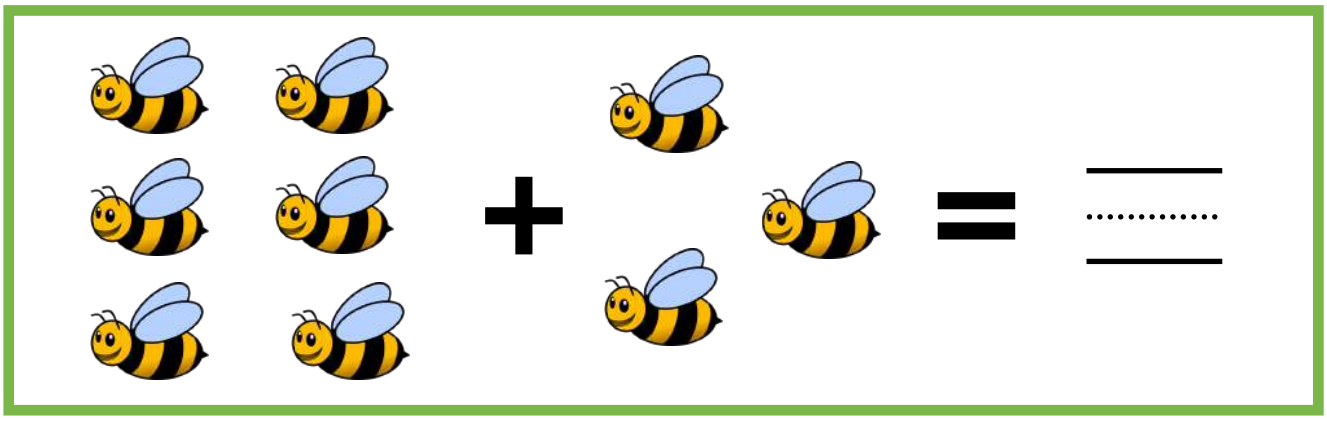

© legoglektie.dk

Minus

4 æbler var på et træ
2 æbler faldt af.

4 - 2 = ☐

7 æbler var på et træ
2 æbler faldt af.

7 - 2 = ☐

©legoglektie.dk

Plus

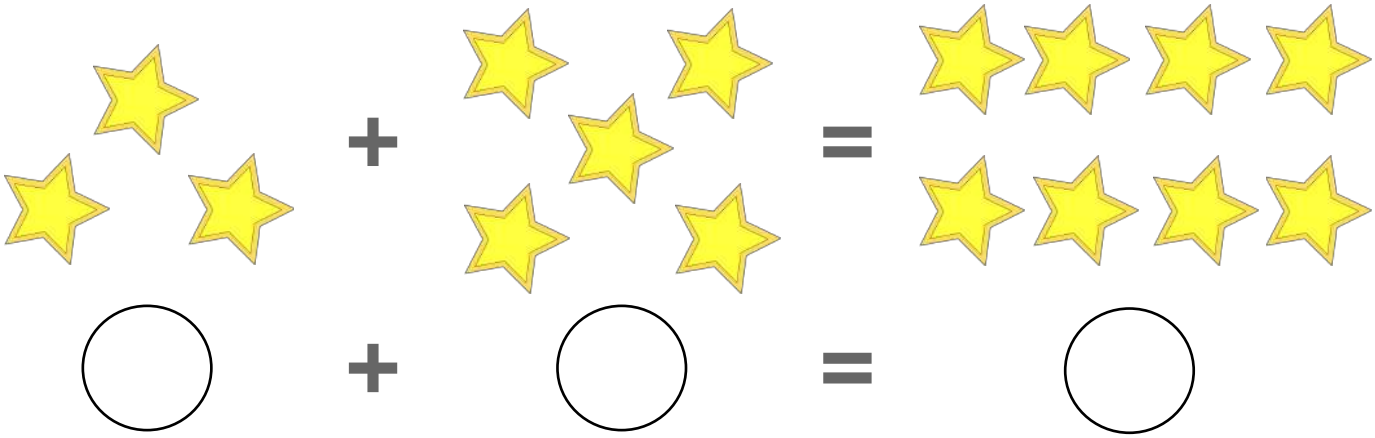

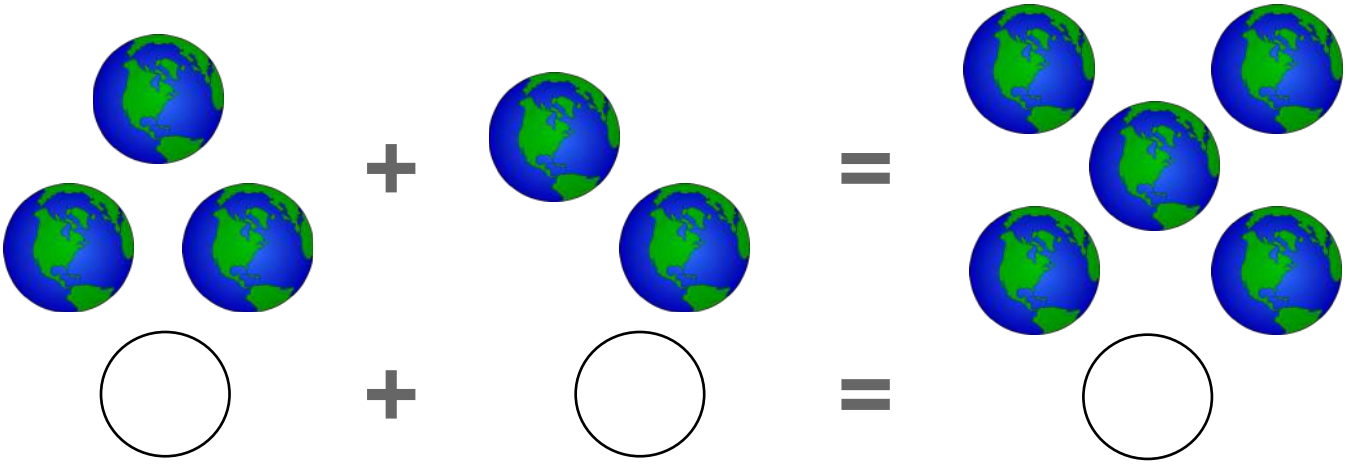

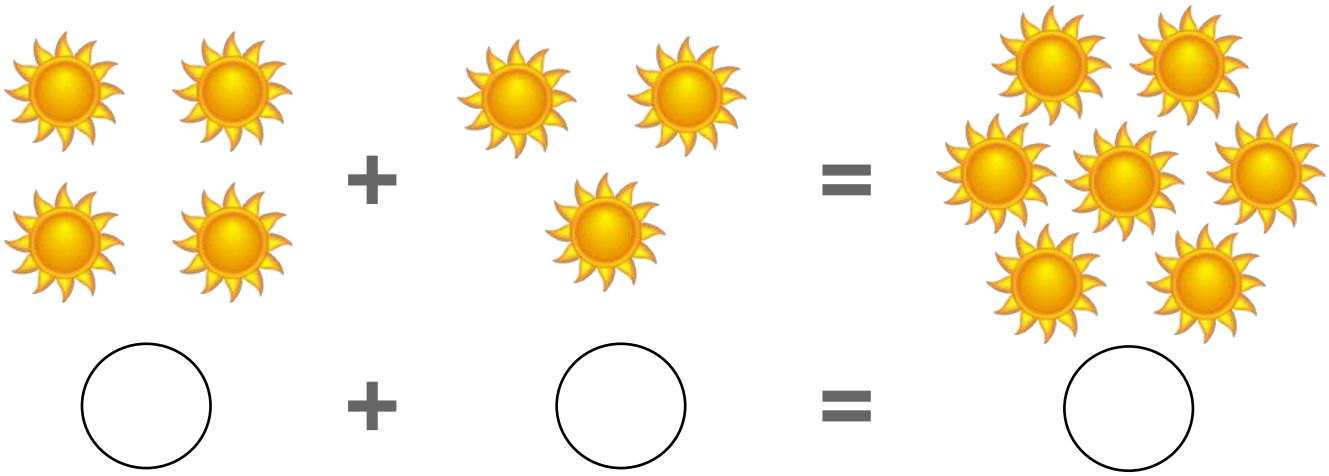

© legoglektie.dk

Plus

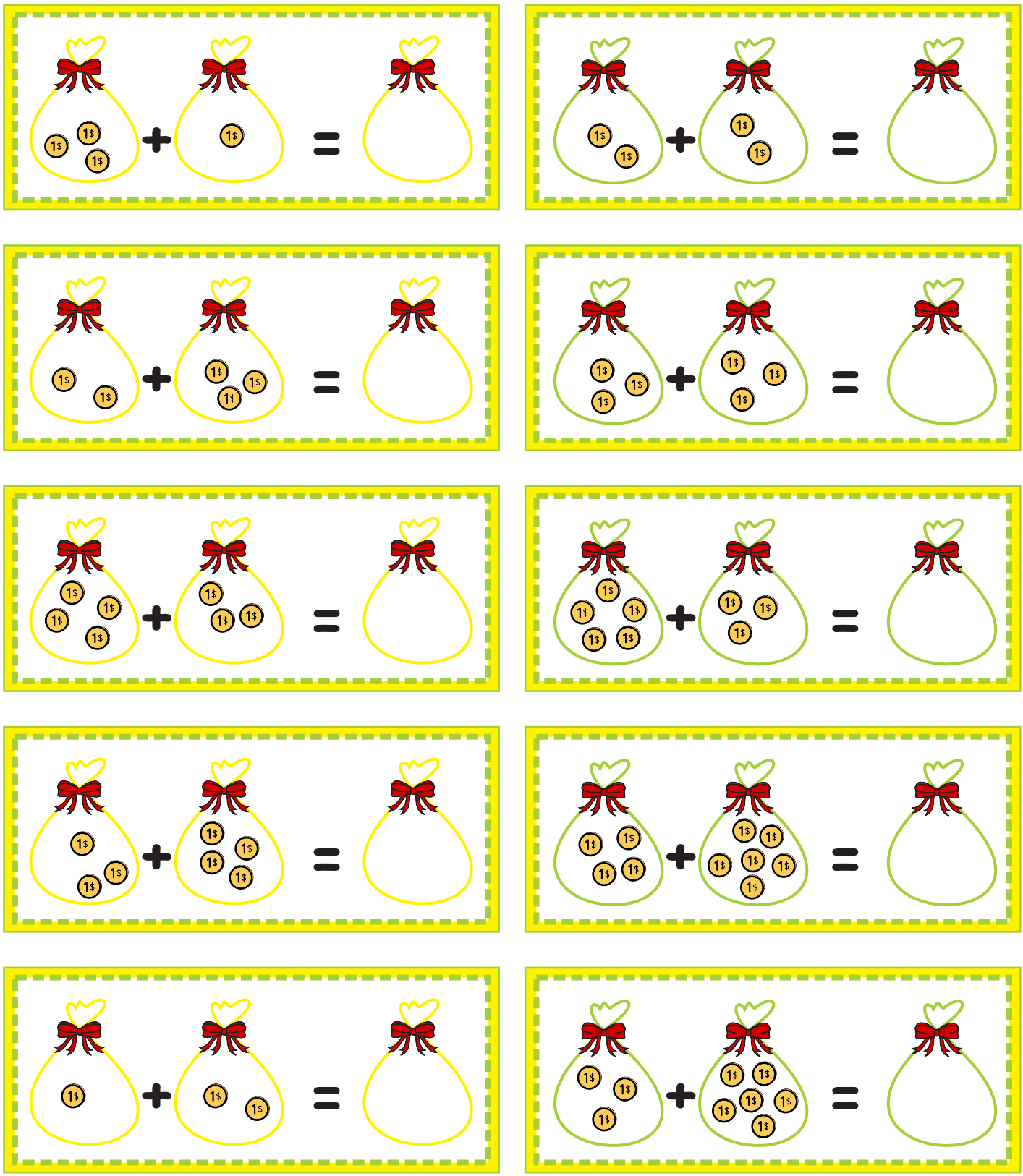

Tæl mønterne og skriv tallet.

©legoglektie.dk

Plus

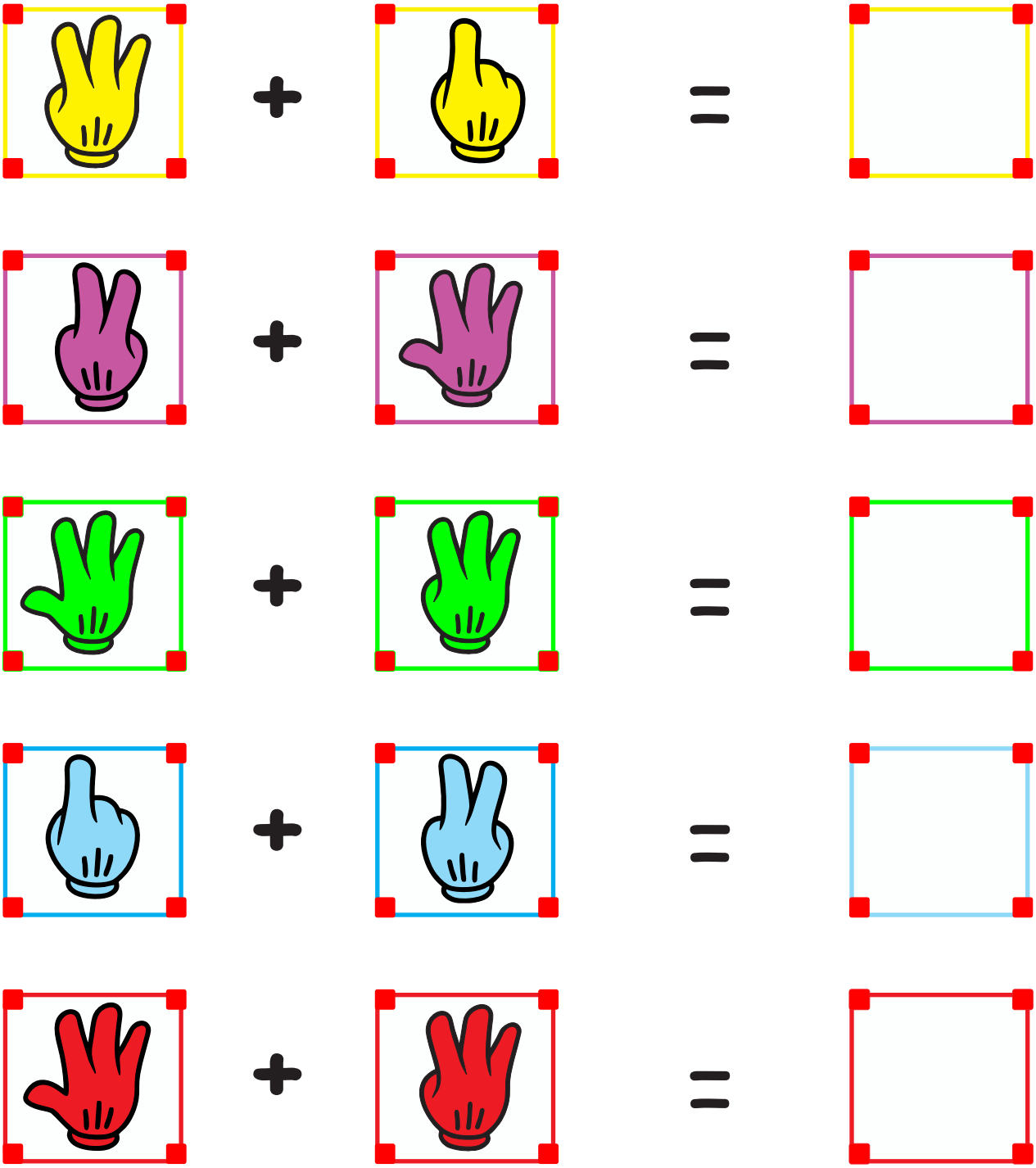

Tæl fingerne og skriv hvor mange der er I alt.

©legoglektie.dk

Plus

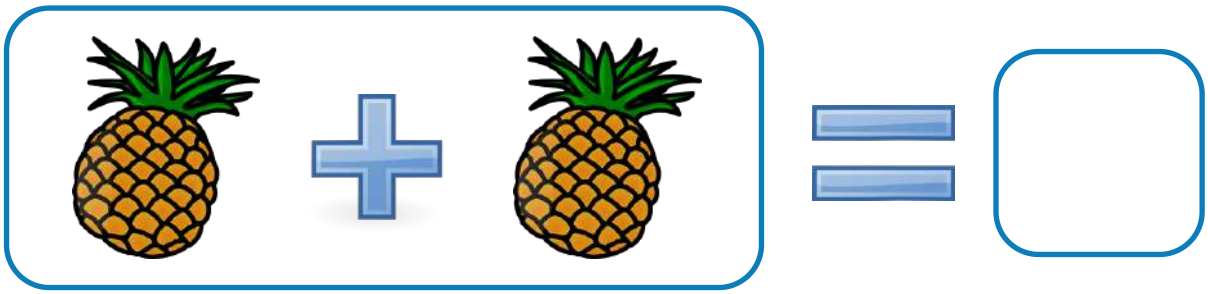

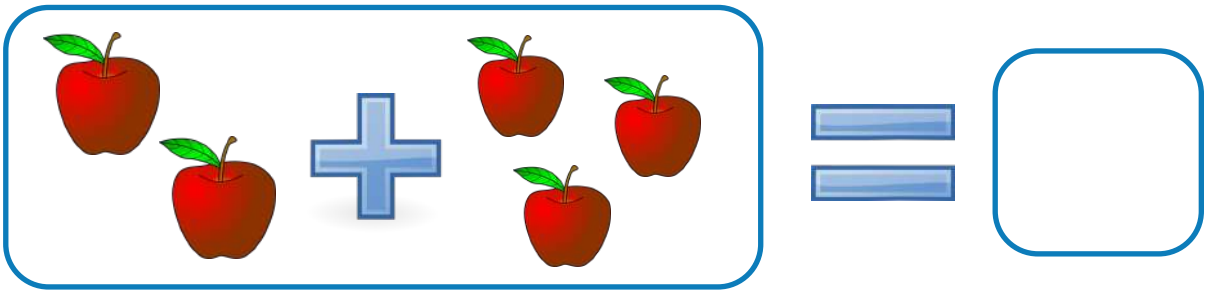

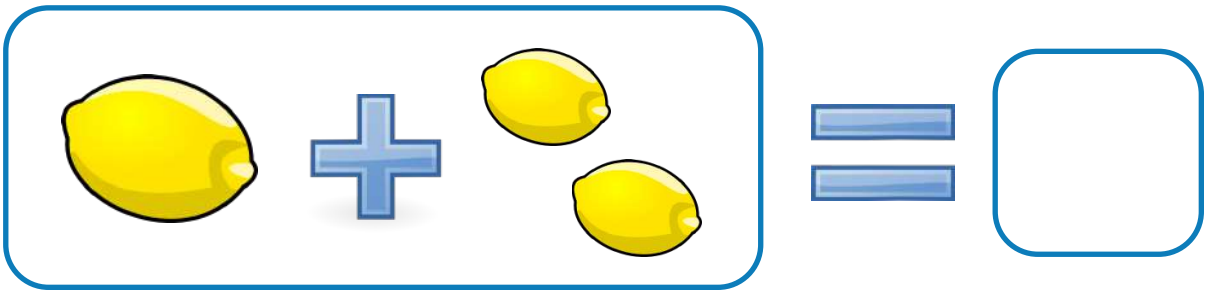

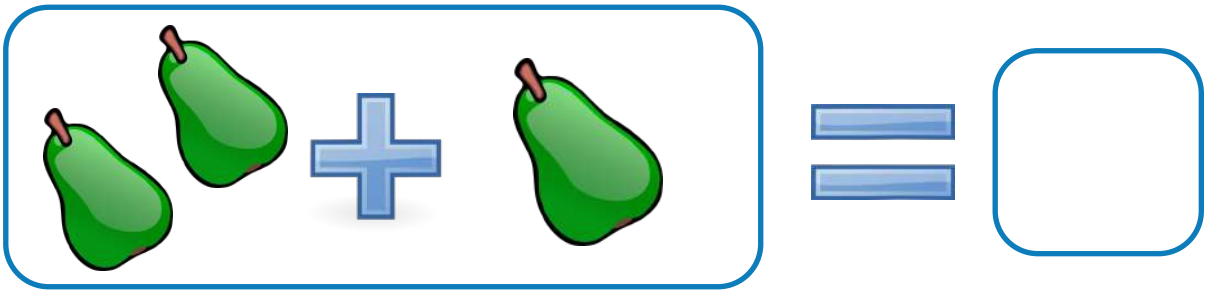

© legoglektie.dk

Plus

Hvor mange prikker er der i alt. Tæl, farv og skriv.

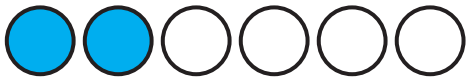

2 + 4 =

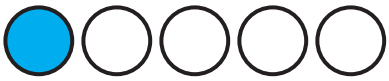

1 + 4 =

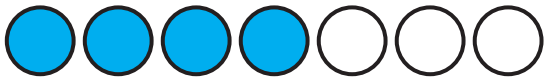

4 + 3 =

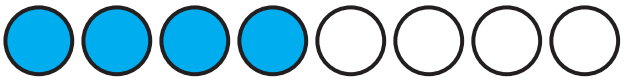

4 + 4 =

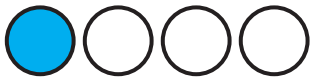

1 + 3 =

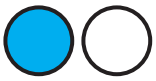

1 + 1 =

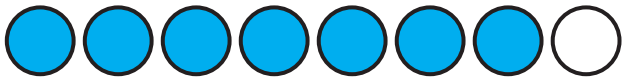

7 + 1 =

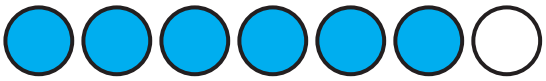

6 + 1 =

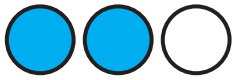

2 + 1 =

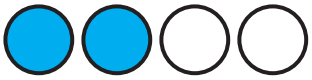

2 + 2 =

©legoglektie.dk

Plus

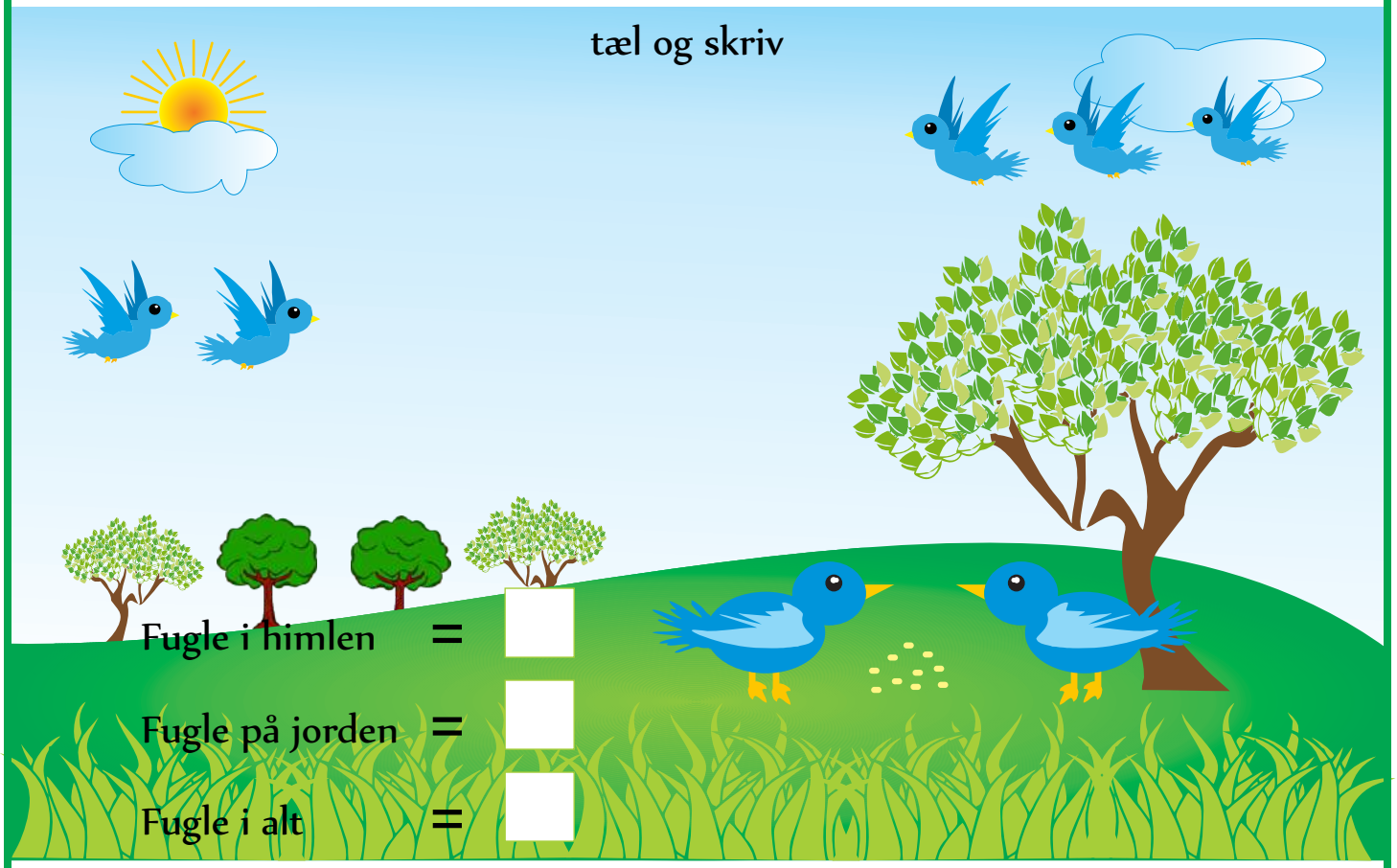

tæl og skriv

Fugle i himlen = ☐

Fugle på jorden = ☐

Fugle i alt = ☐

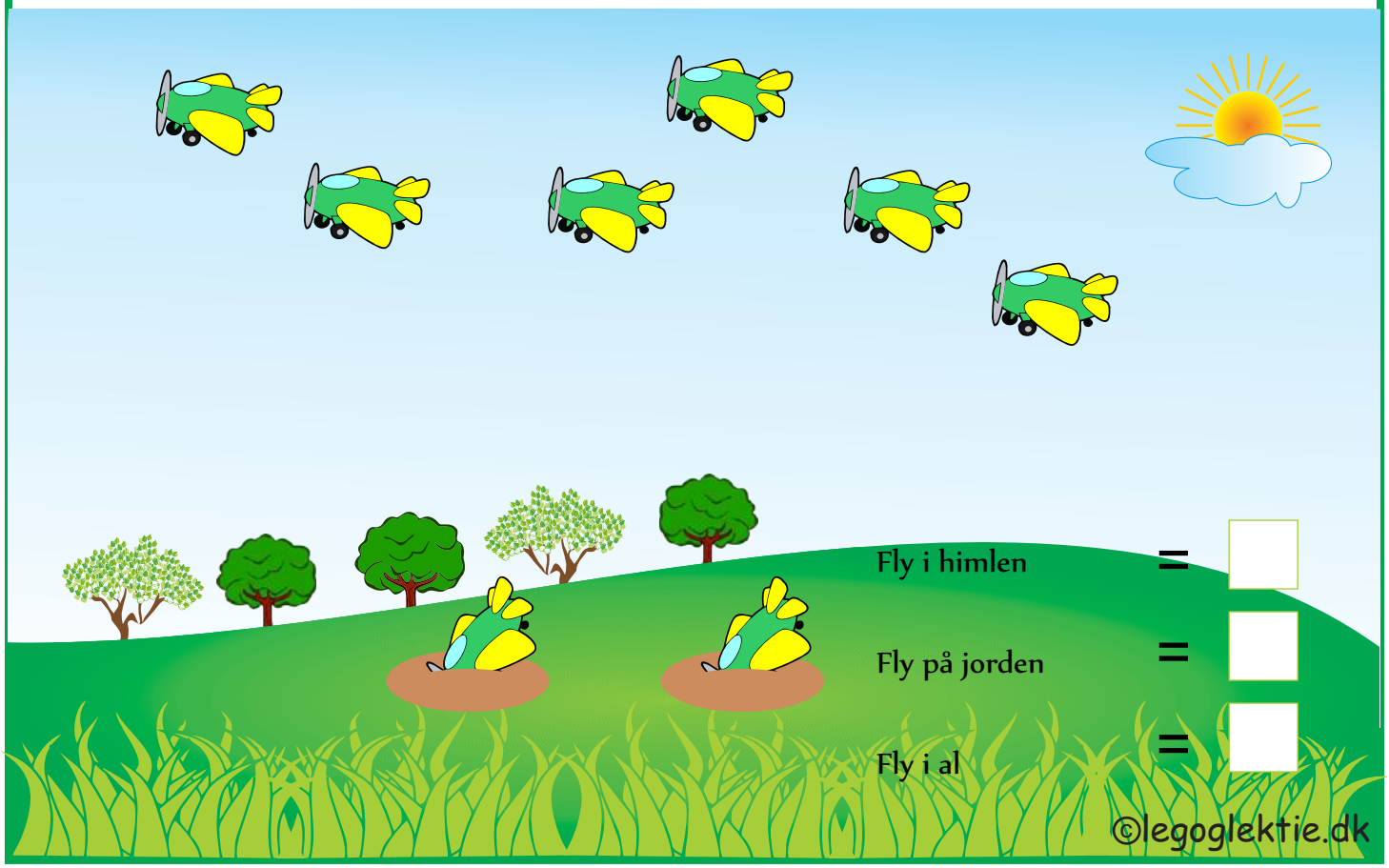

Fly i himlen = ☐

Fly på jorden = ☐

Fly i al = ☐

©legoglektie.dk

Plus

Plus tallene og skriv resultatet.

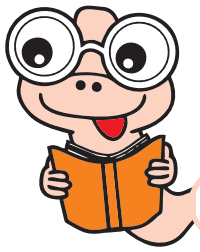

2 + 1 = ___

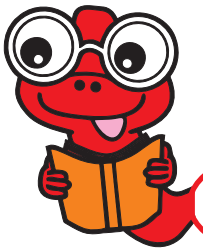

2 + 3 = ___

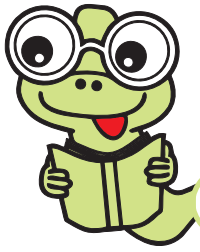

3 + 2 = ___

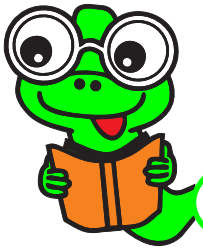

4 + 2 = ___

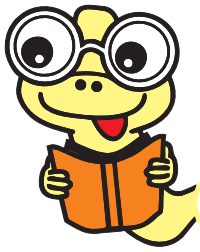

1 + 4 = ___

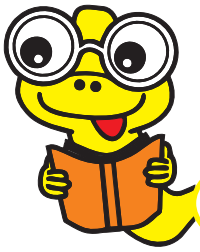

6 + 3 = ___

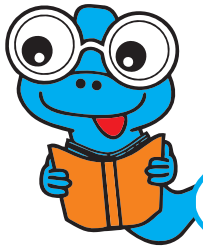

4 + 2 = ___

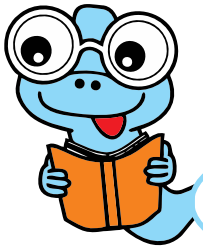

5 + 1 = ___

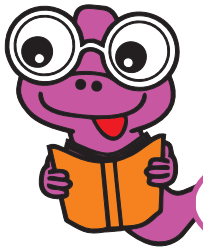

3 + 3 = ___

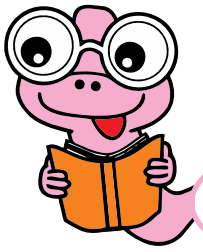

1 + 1 = ___

©legoglektie.dk

Plus

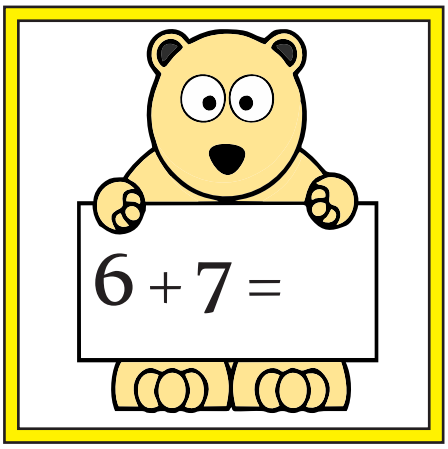

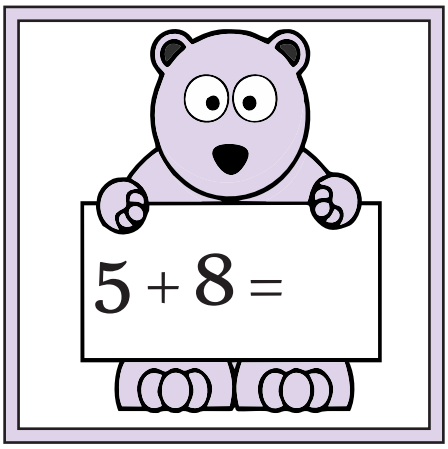

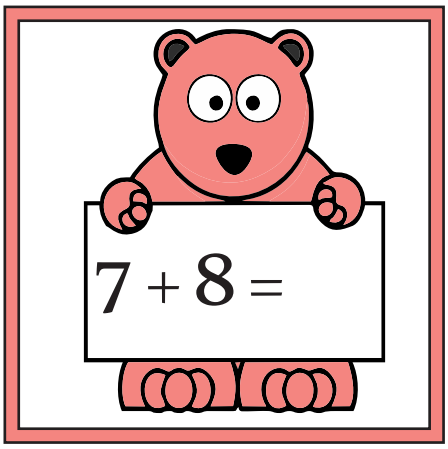

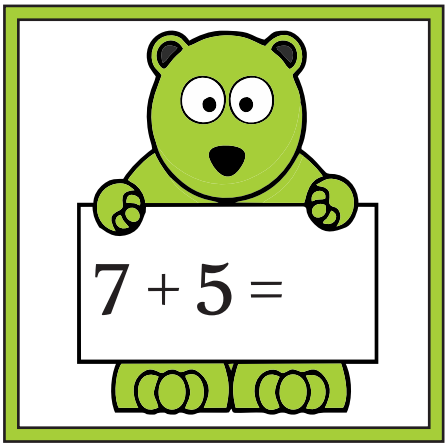

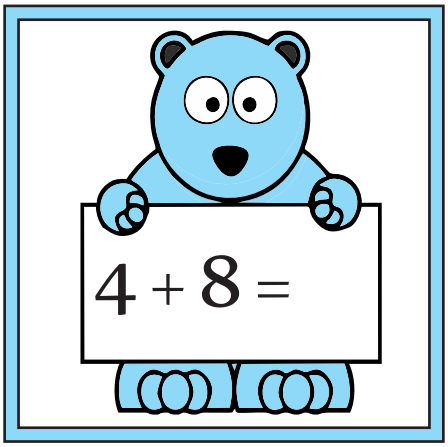

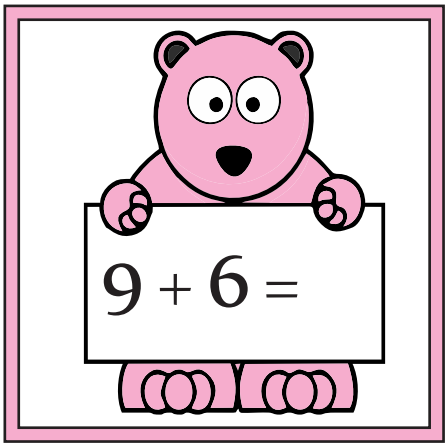

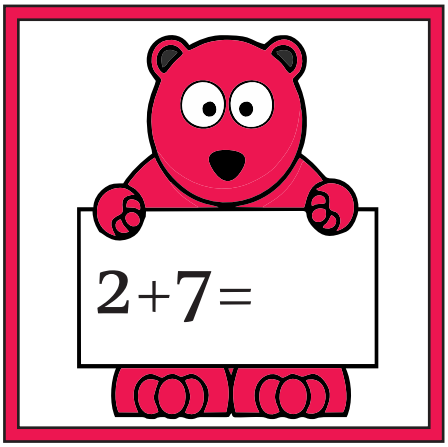

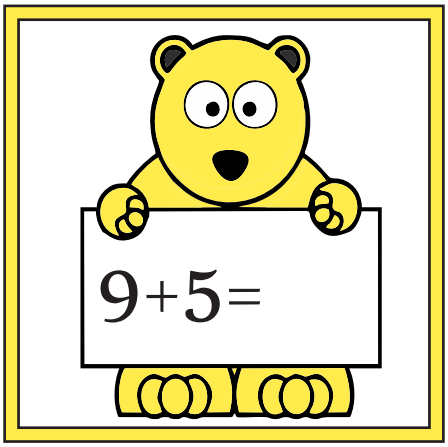

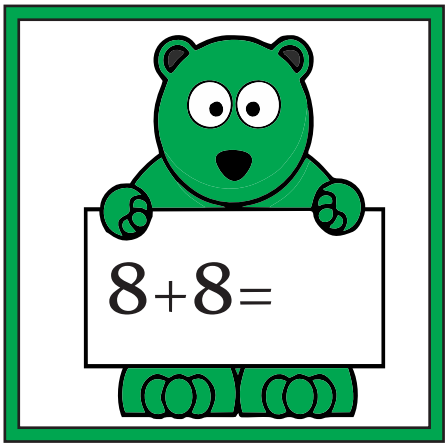

Udregn og skriv det rigtige tal.

©legoglektie.dk

Plus

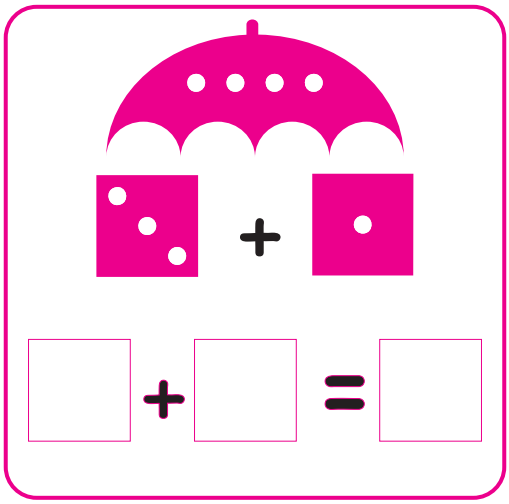

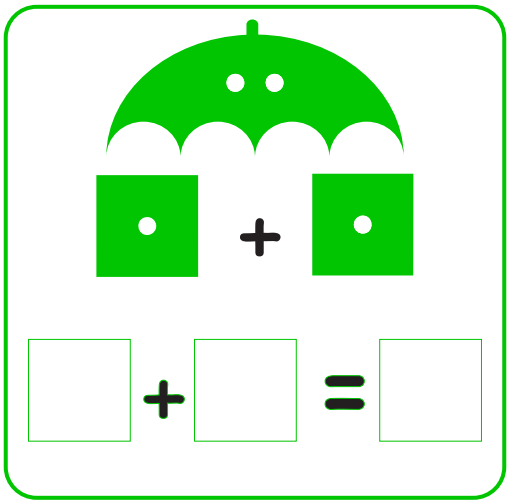

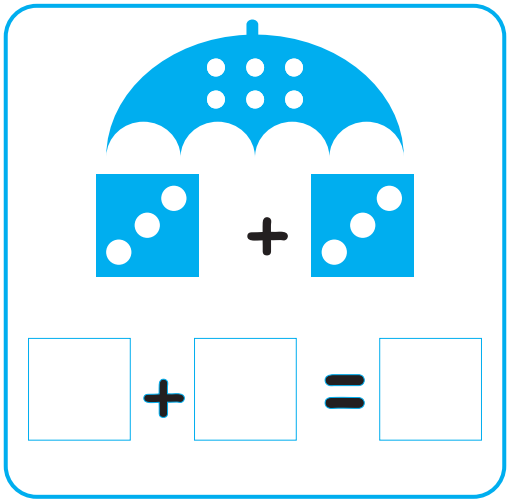

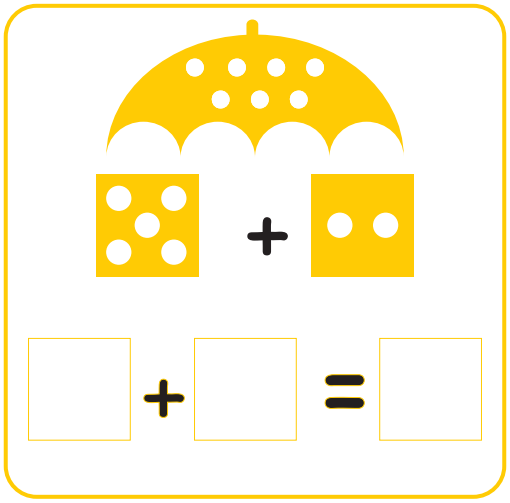

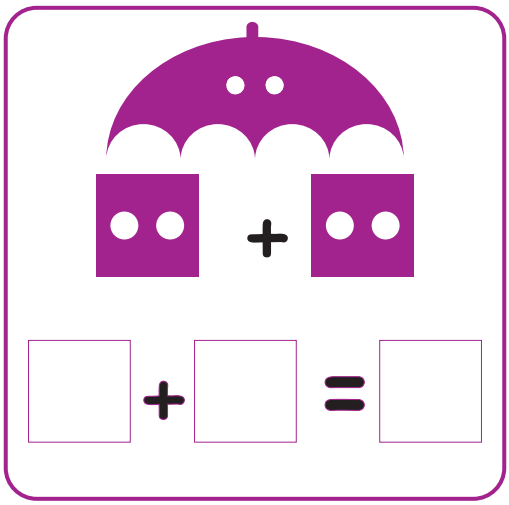

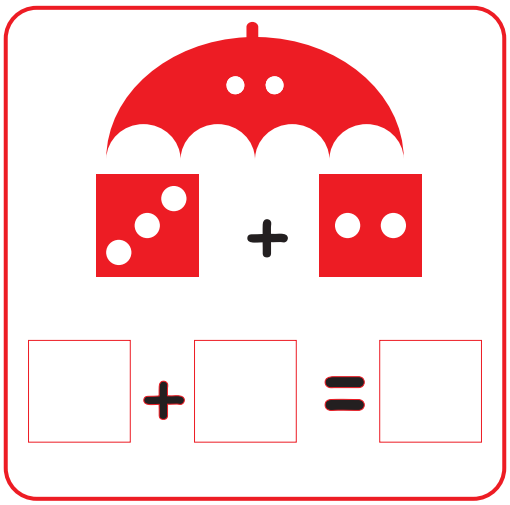

Tæl prikkerne og skriv tallet.

©legoglektie.dk

Plus

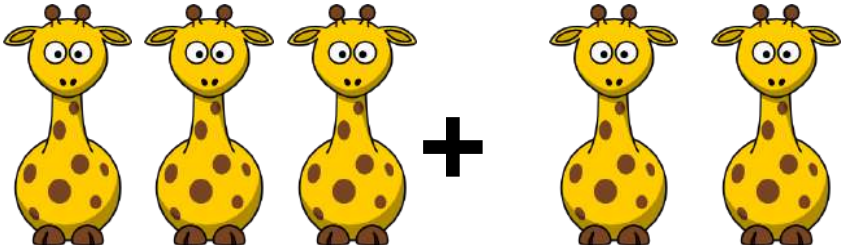

+ = ____

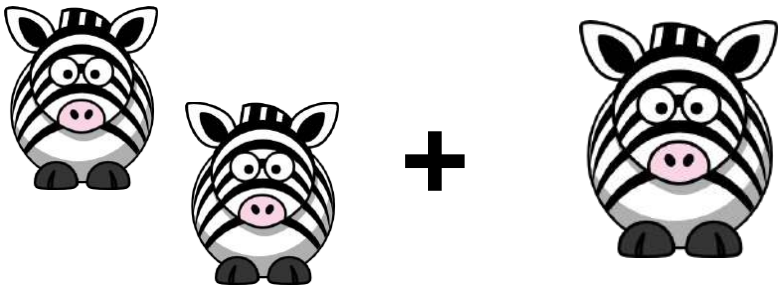

+ = ____

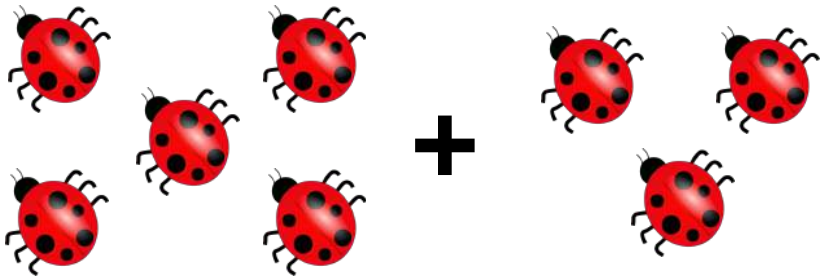

+ = ____

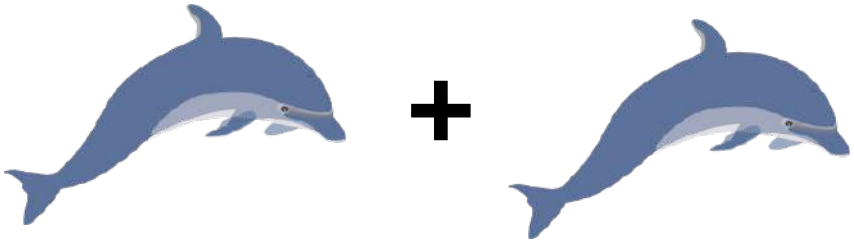

+ = ____

© legoglektie.dk

Plus

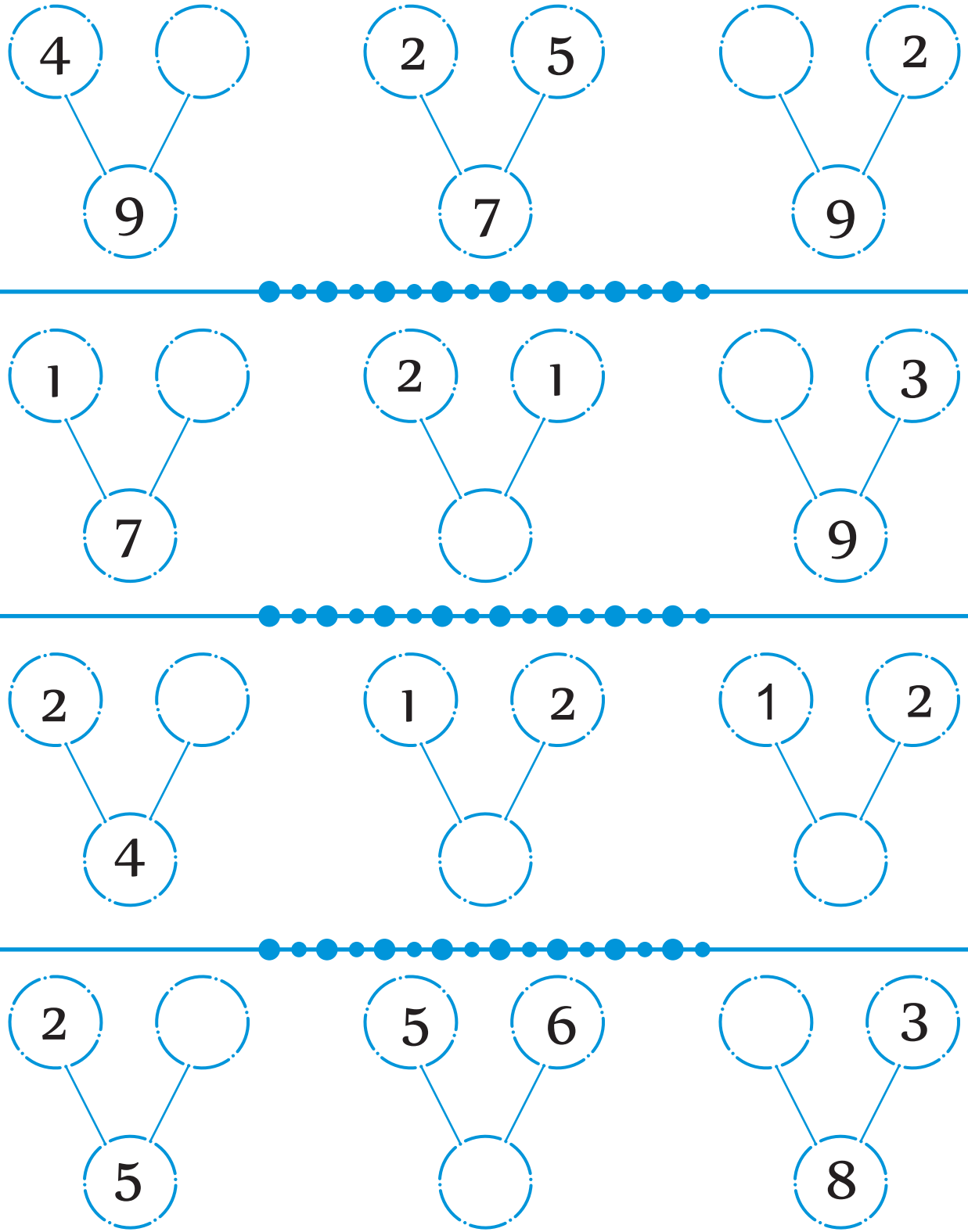

Skriv det tal der mangler, så tallet nederst bliver rigtigt.

©legoglektie.dk